CAMBRIDGE INTERNATIONAL EXAMINATIONS

General Certificate of Education Advanced Level

GEOGRAPHY **9696/2, 9696/3**

PAPERS 2 AND 3 Advanced Geography Options

INSERT

OCTOBER/NOVEMBER SESSION 2002

3 hours

INSTRUCTIONS TO CANDIDATES

This insert contains the Figures referred to in the questions.

This insert consists of 8 printed pages.

(NH/CG) S15588/3
© CIE 2002

University of Cambridge Local Examinations Syndicate

[Turn over

https://xtremepape.rs/

Figures 1A, 1B, 2, 3 and 4 are for use with Paper 2, Advanced Physical Options.

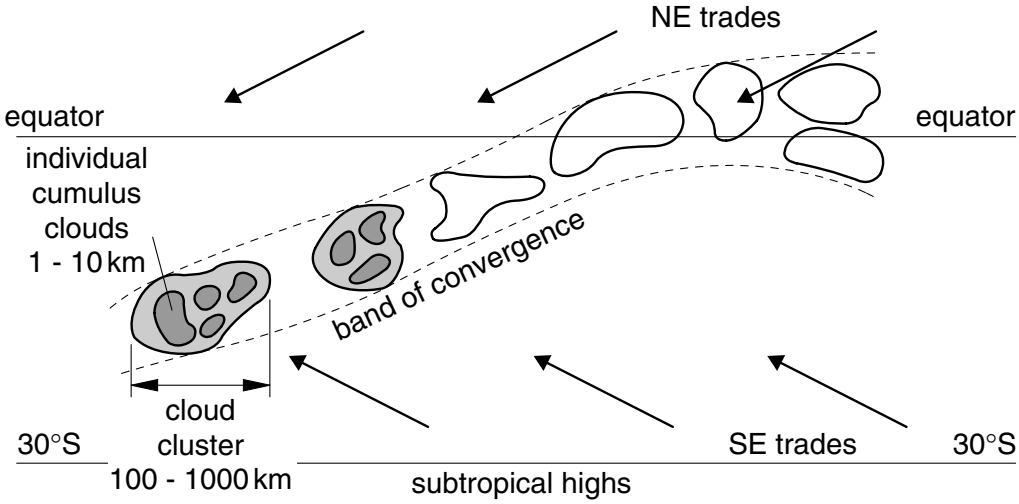

Fig. 1A for Question 2

Plan view of the ITCZ

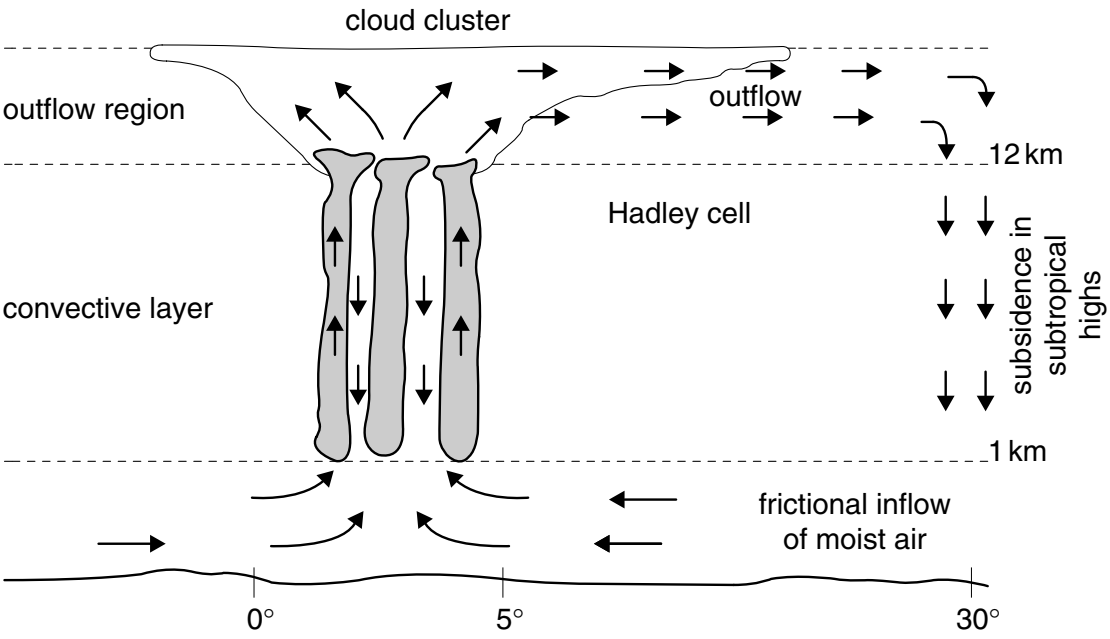

Fig. 1B for Question 2

Cross section of the ITCZ

https://xtremepape.rs/

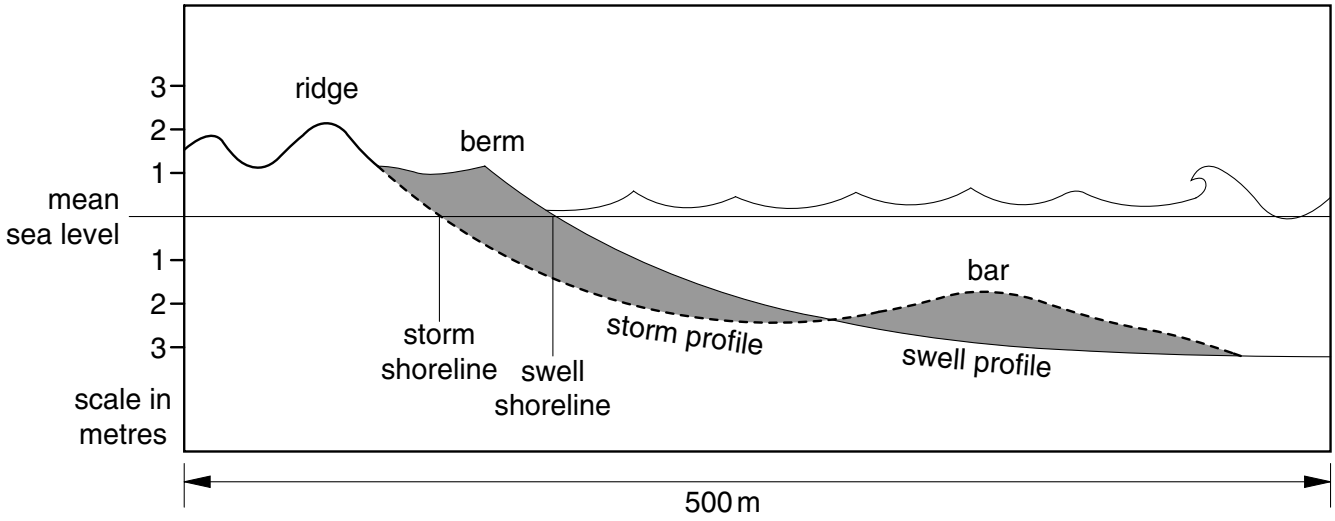

Fig. 2 for Question 4

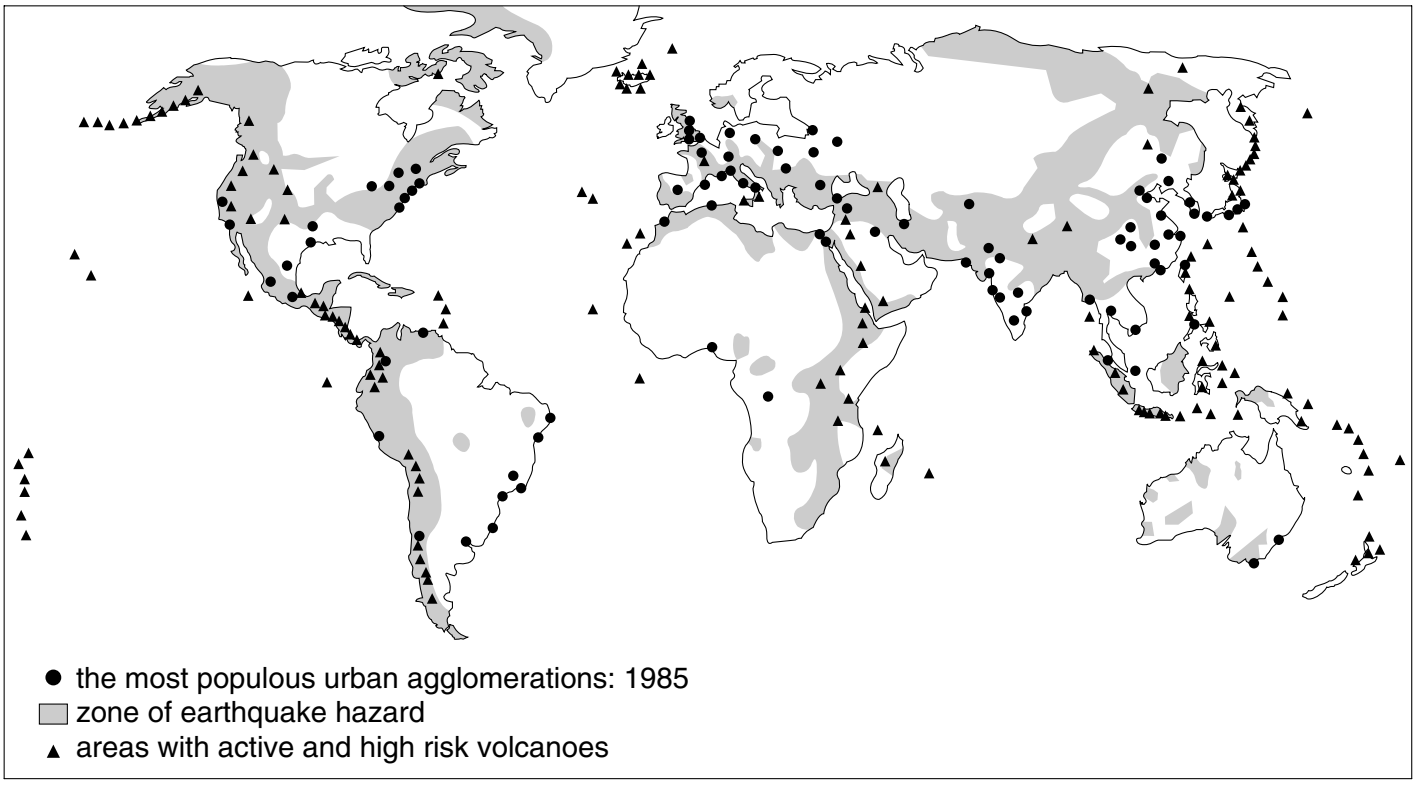

Fig. 3 for Question 6

https://xtremepape.rs/

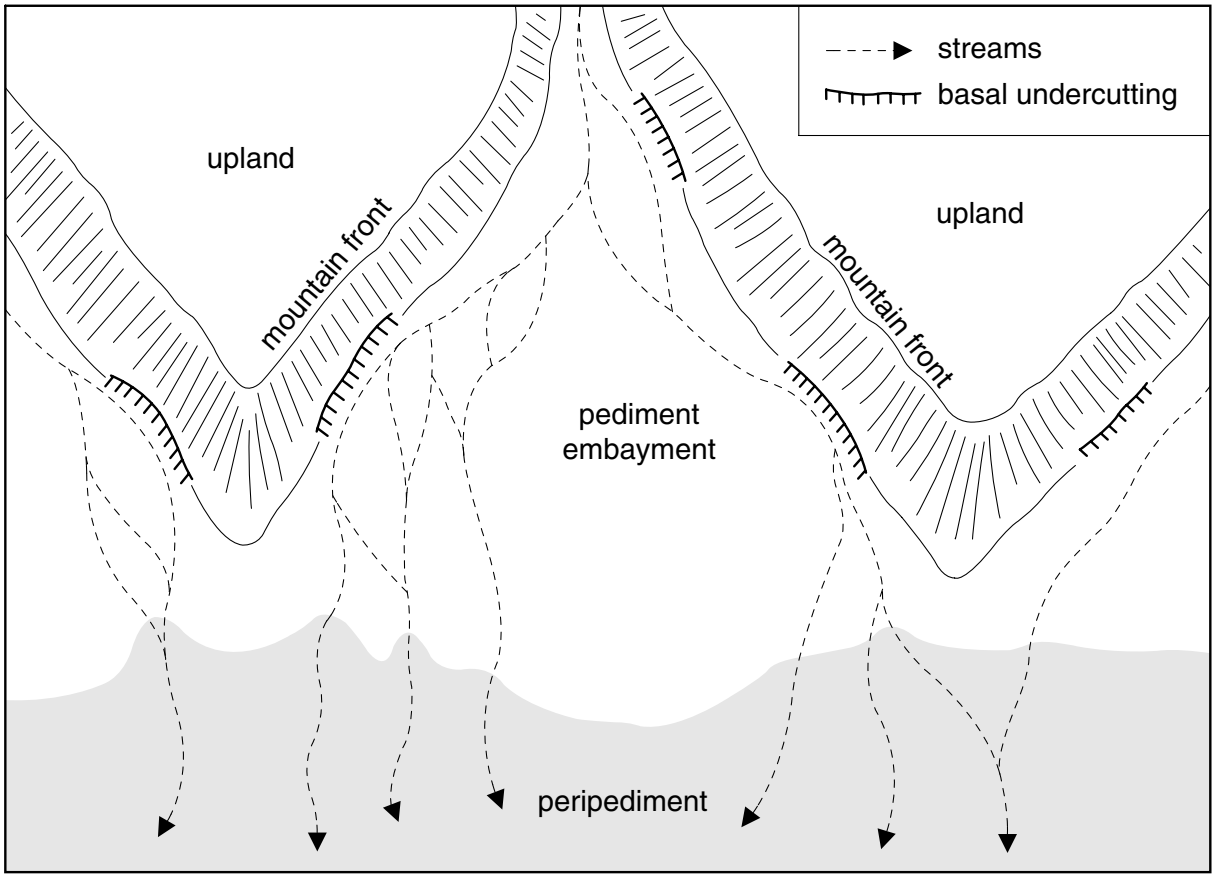

Fig. 4 for Question 8

https://xtremepape.rs/

Figures 5, 6, 7A, 7B and 8 are for use with Paper 3, Advanced Human Options.

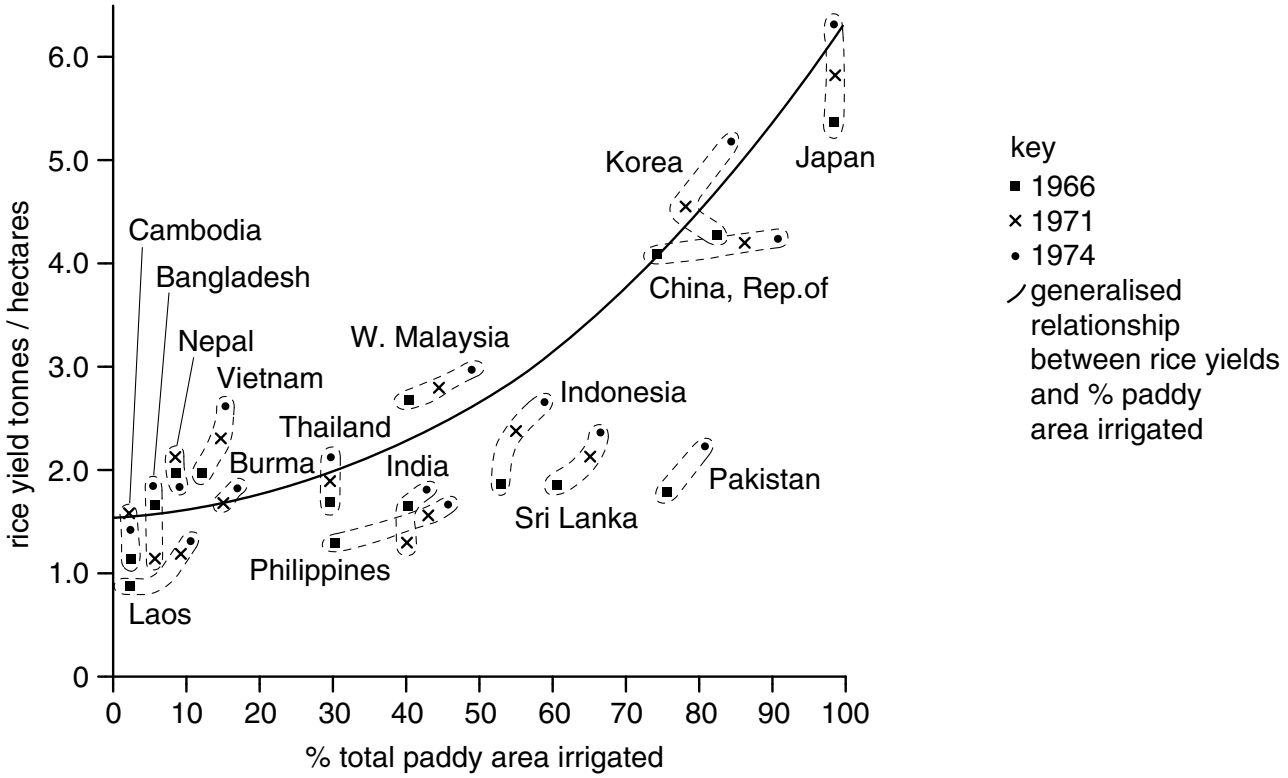

Fig. 5 for Question 9

Changing rice yields in Asia, 1966, 1971 and 1974

https://xtremepape.rs/

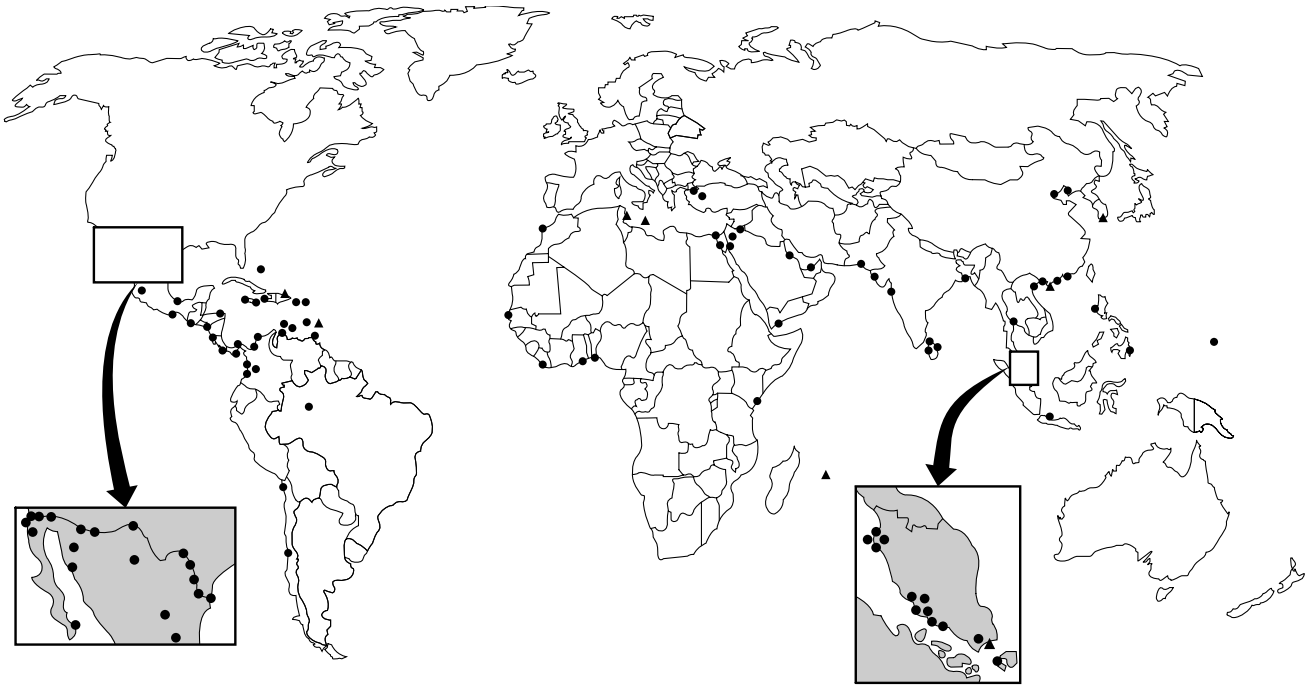

Fig. 6 for Question 10

Distribution of export processing zones, 1999

key
▲ multiple sites
● single sites

https://xtremepape.rs/

Fig. 7A for Question 14

Tourism in the Spanish Balearic islands

Balearic resorts to introduce 'eco-tax'

From Giles Tremlett in Madrid

Tourists visiting Majorca and other Spanish holiday islands will soon be ordered to pay a green tax to help pay for the damage they inflict on some of Spain's most beautiful natural landscapes.

The £10 per head tax will either be levied at airports or added to the hotel bills of the millions of tourists who travel each year to Majorca, Ibiza, Minorca and Formentera.

The proceeds from the tax, expected to be £90 million a year, will be used to repair the harm done by more than 30 years of intensive tourism in Europe's busiest holiday spot, according to plans put forward by the islands' government.

This has been proposed by a coalition of Greens, Socialists and island nationalists who won recent elections in the Islands on a political platform that pledged to put a halt to further tourism developments.

The issue was popular with native Majorcans, even though they have become Spain's richest people thanks to tourism. Voters decided they had had enough of drunken package tourists. They were also concerned that a fifth of the island is now in foreign hands.

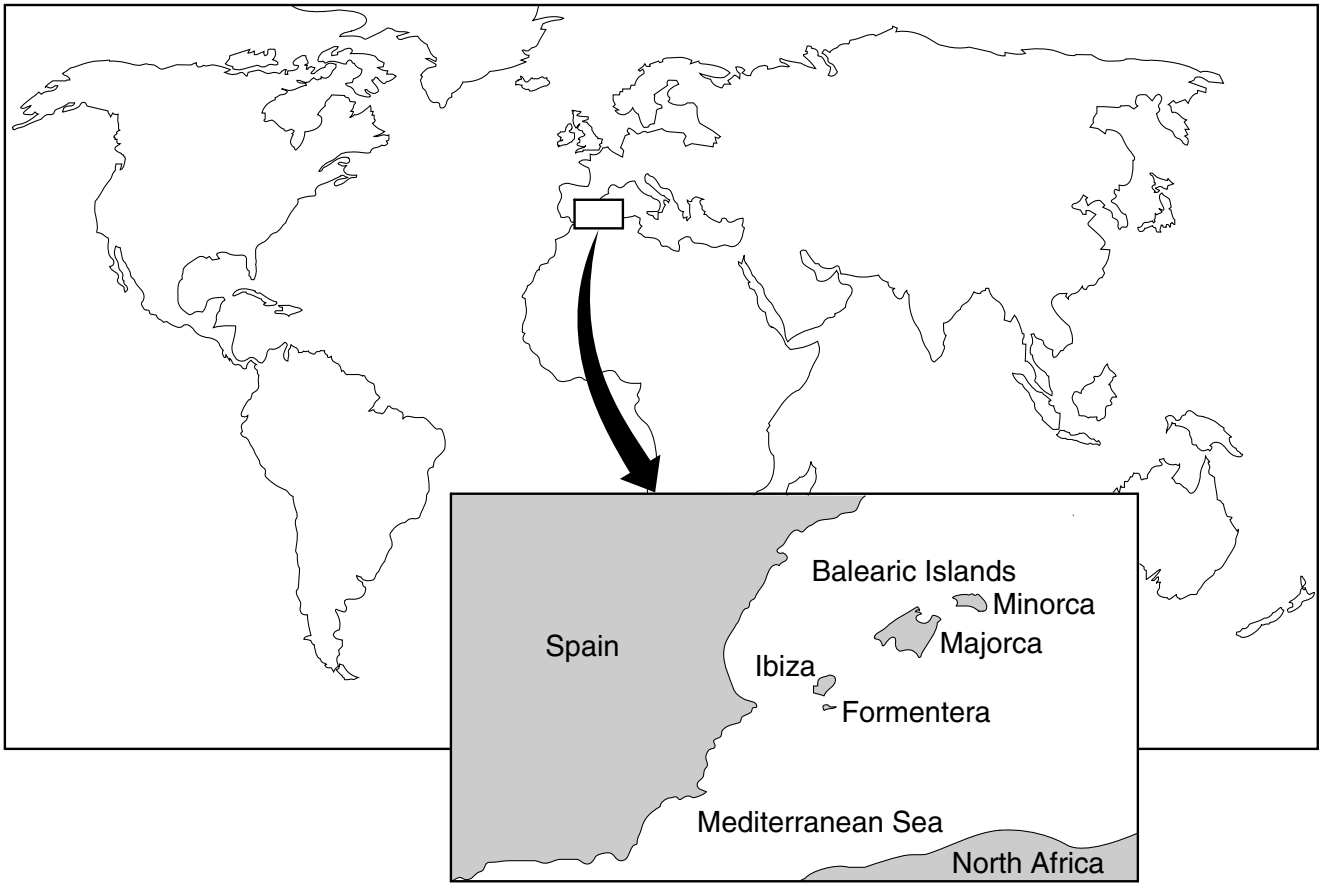

Fig. 7B for Question 14

Tourism in the Spanish Balearic islands

https://xtremepape.rs/

Fig. 8 for Question 15

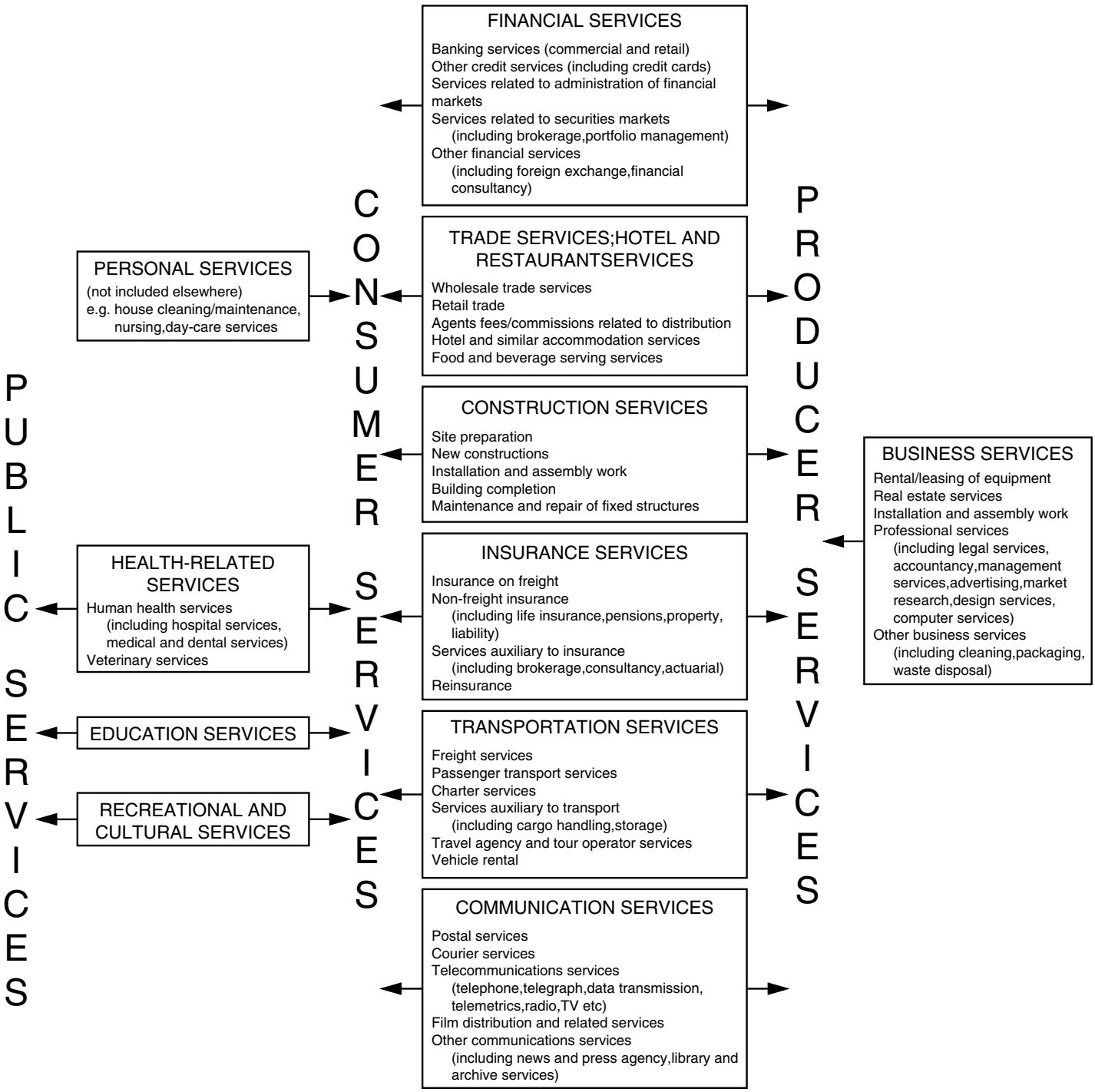

A classification of the services industry

https://xtremepape.rs/